Name: _____

March 20th	**5-a-day**	**Numeracy**
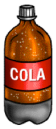 Nick buys a cola for 84p. How much change will he receive from £1?		
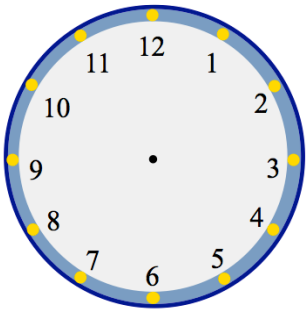	Show the time 8:15 on the clock	
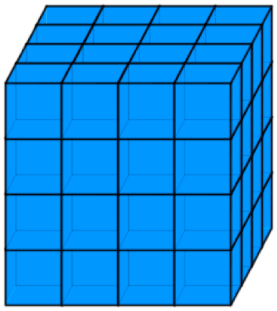	If each cube is 1cm³, what is the volume of this shape?	
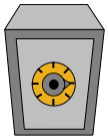 A safe usually costs £240 It is reduced in price by 20%	What is the reduction?	
Work out ⅔ of 453		