Name: _____

April 12th	**5-a-day**	**Numeracy**
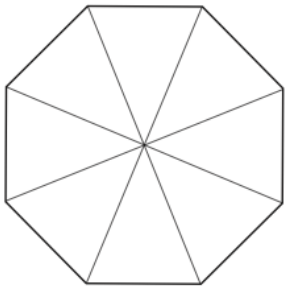	Shade in 75% of this shape	
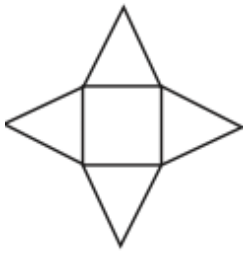	This is the net of which solid? How many edges does that solid have?	
Write down all the factors of 33		
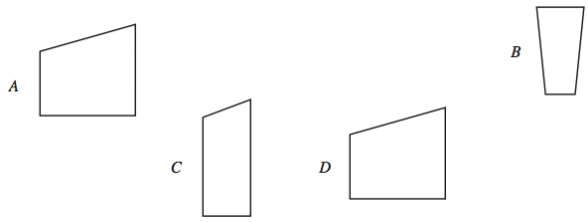	Which shapes are congruent?	
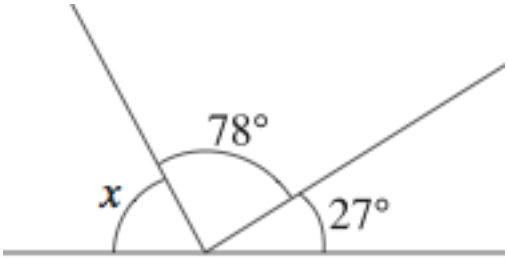	Find x	