Name: _____

April 18th	**5-a-day**	**Numeracy**
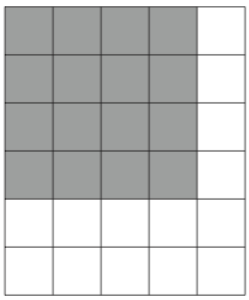	What fraction of the shape is shaded? Give your answer in its simplest form.	
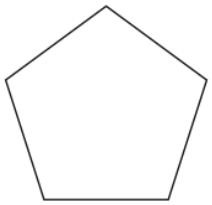 Name _____	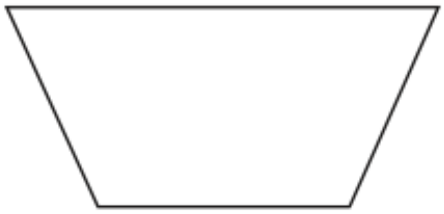 Name _____	
Write two million in figures	Write twelve thousand and twelve in figures	
Draw a circle On your circle, draw the radius		
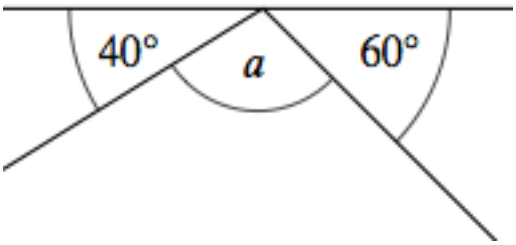	What is the sum of the angles in a kite?	