Name: _____

April 7th	5-a-day	Numeracy

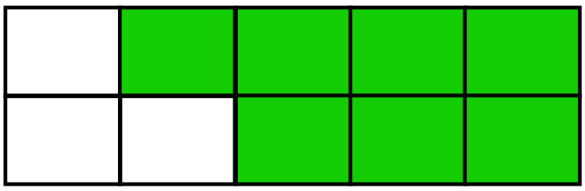

What fraction of this shape is shaded?

What percentage is not shaded?

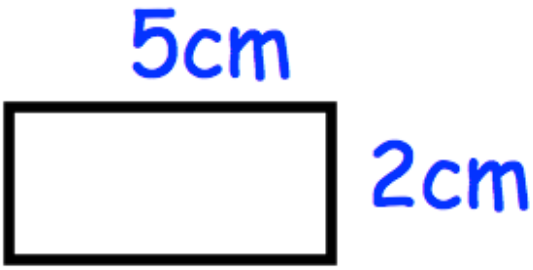

Calculate the perimeter

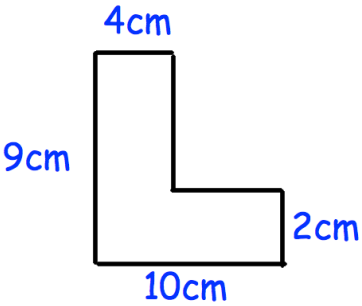

Calculate the perimeter

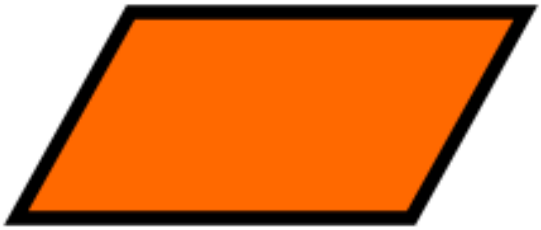

How many lines of symmetry?

Order of rotational symmetry?

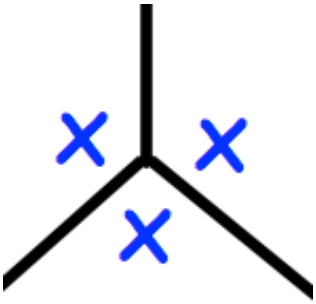

Find x