Name: _____

June 28th	**5-a-day**	**Numeracy**
Draw shape with two lines of symmetry		
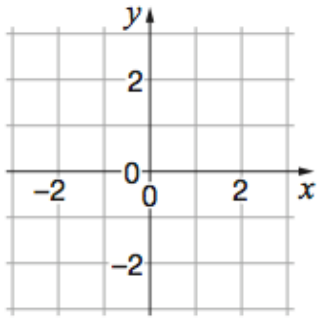	Plot the coordinate (1, -2)	
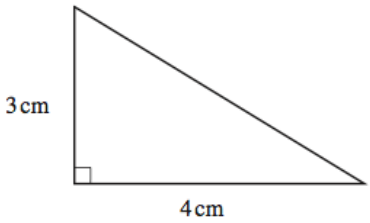	Draw a rectangle with the same area as this triangle.	
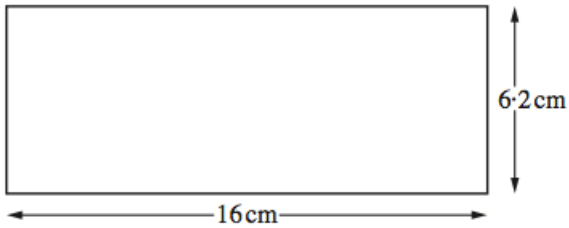	Calculate the perimeter of this rectangle	
The perimeter of the shape is 8x + 7 Work out an expression for the missing side	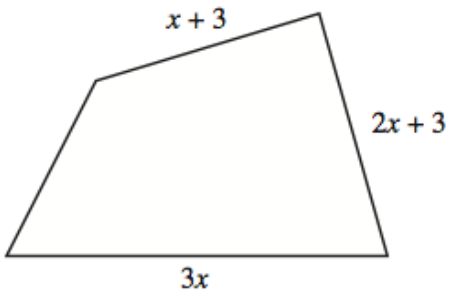	