Name: _____

May 1st	**5-a-day**	**Numeracy**

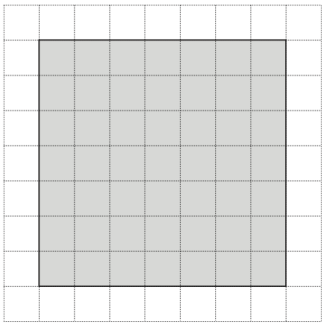

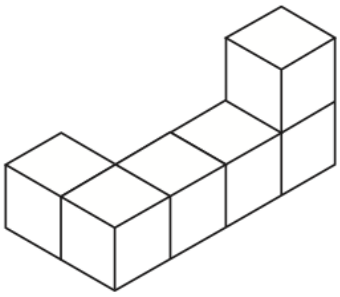

This square is drawn on a centimetre squared grid.

Find the area

This solid is made from one-centimetre cubes

Find the volume

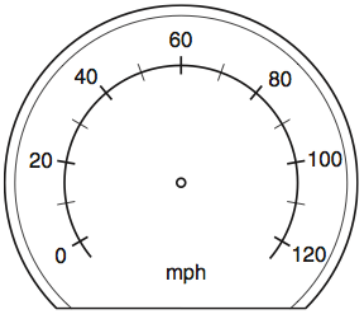

Show 35mph on the speedometer

Find the value of 5x + 3y when
x = 6 and y = 7

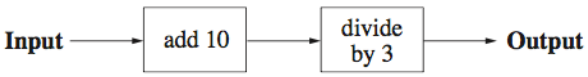

Find the output if the input is 11