Name: _____

May 26th	**5-a-day**	**Numeracy**
Write down the value of 9^2		Write down the value of 2^3
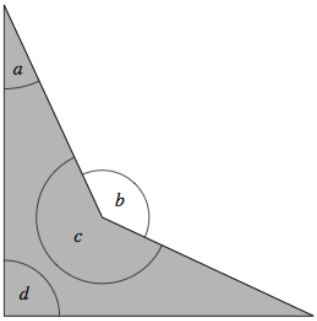		angle ..... is an obtuse angle angle ..... is a right angle angle ..... is an acute angle angle ..... is a reflex angle
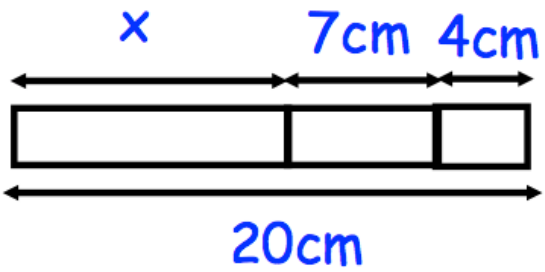		Find x
The expression in each block is found by adding the two blocks directly beneath it. Find the missing expressions.		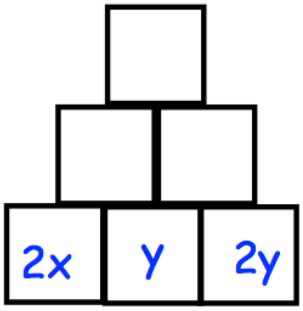
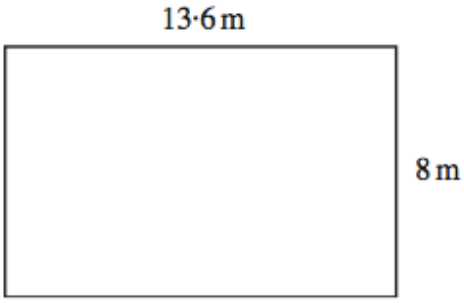		Find the perimeter