Name: _____ 5-a-day Numeracy

9th April

Corbettmaths

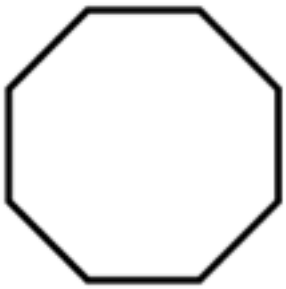	Name this shape
Georgina has 100 counters. 17 are white 29 are purple The rest are silver	How many counters are silver?
24p + 30p + 63p = Give your answer in pounds	
1 litre costs 60p 3 litres costs?	¼ litre costs?
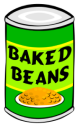 A tin weighs 300g How many more grams than 1kg, is the mass of four tins?	

© Corbettmaths 2015