**10th December**

Corbettmaths

| | |
|---|---|
| 23 x 100 | 210 ÷ 10 |
| Kelly earns £90 and she saves £60 of it.<br><br>What fraction of the money did she save? | |
| Show the time twenty to seven on the clock. | 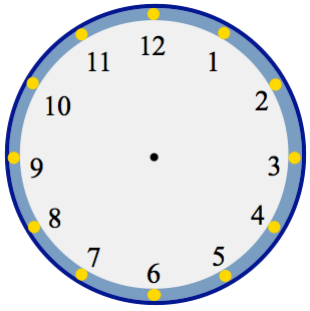 |
| 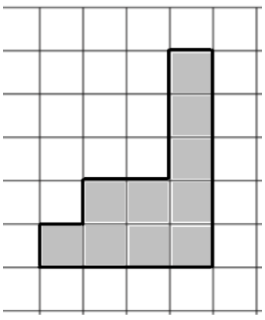 | The shape is drawn on a centimetre grid.<br><br>Work out the perimeter |
| Draw a kite | Draw a rhombus |

© Corbettmaths 2015