27th July

Corbettmaths

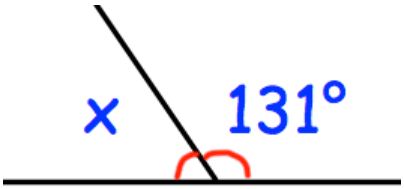

Find x

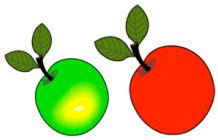

A red apple cost 27p
A green apple cost 28p

What is the total cost for two red apples and one green apple?

Arrange in order:

3.4 3 3.331 3.5 3.42

from smallest to largest

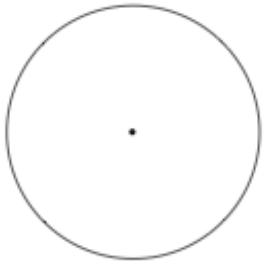

Draw a diameter on the circle

Work out 293 x 25

© Corbettmaths 2015