Name: _____ 5-a-day Foundation Plus

6th April

Corbettmaths

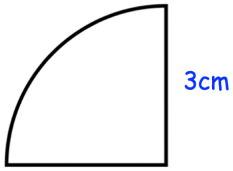

Find the perimeter

A biased dice is rolled 500 times.

The probability of a 5 is 0.35.

How many 5's are expected?

Simplify

$$\frac{4^5 \times 4^6}{4^3}$$

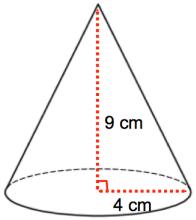

Calculate the volume of the cone

3.6 has been rounded to one decimal place.

Write down an inequality to show the range of possible actual values.

Name: _____ 5-a-day Foundation Plus

6th April

Corbettmaths

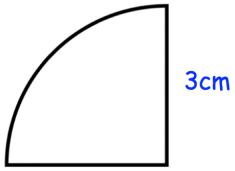

Find the perimeter

A biased dice is rolled 500 times.

The probability of a 5 is 0.35.

How many 5's are expected?

Simplify

$$\frac{4^5 \times 4^6}{4^3}$$

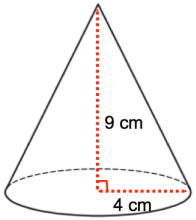

Calculate the volume of the cone

3.6 has been rounded to one decimal place.

Write down an inequality to show the range of possible actual values.

© Corbettmaths 2015 www.corbettmaths.com