Name: _____ 5-a-day Foundation

16th April

Corbettmaths

5 11 23 ....

The rule for this sequence is:

"Multiply by 2 and then add 1"

What are the next two numbers in the sequence?

A TV normally costs £420

In a sale, there is a 15% discount

What is the discount in pounds?

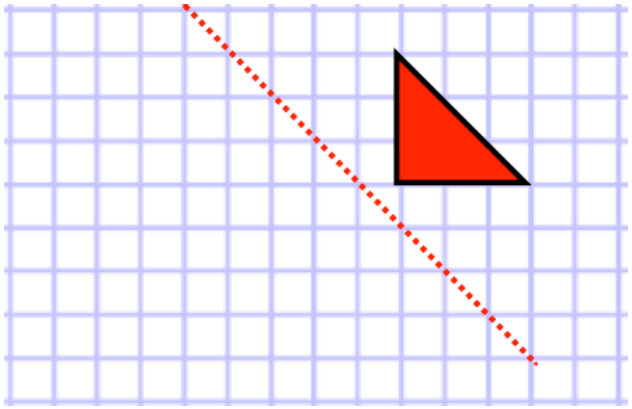

Reflect the triangle in the mirror line

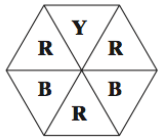

What is the probability of a B?

If the spinner is spun 100 times, how many R's would you expect?

Name: _____ 5-a-day Foundation

16th April

Corbettmaths

5 11 23 ....

The rule for this sequence is:

"Multiply by 2 and then add 1"

What are the next two numbers in the sequence?

A TV normally costs £420

In a sale, there is a 15% discount

What is the discount in pounds?

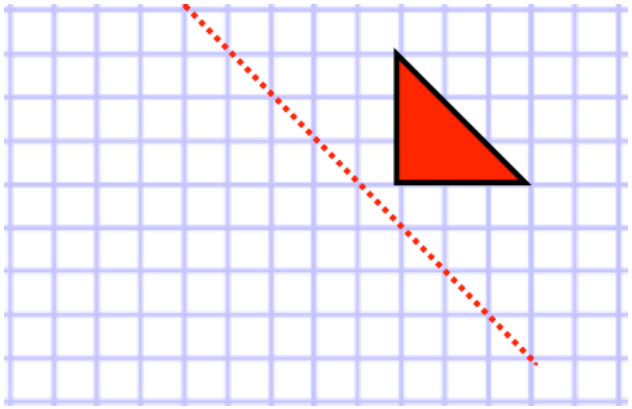

Reflect the triangle in the mirror line

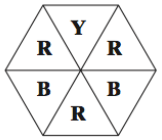

What is the probability of a B?

If the spinner is spun 100 times, how many R's would you expect?

© Corbettmaths 2015 www.corbettmaths.com