Name: _____ 5-a-day Higher

16th April

Corbettmaths

Write the following numbers in order, from smallest to largest

58.9×10^3 *fifty thousand*

6000 5.98×10^4

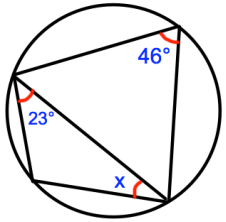

Find x

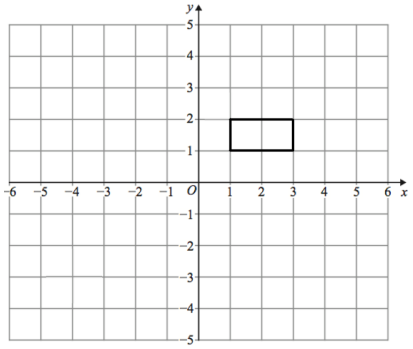

Enlarge the rectangle by scale factor –2, using the origin as centre of enlargement.

The bearing of A from B is 065°

Find the bearing of B from A.

© Corbettmaths 2016

Name: _____ 5-a-day Higher

16th April

Corbettmaths

Write the following numbers in order, from smallest to largest

58.9×10^3 *fifty thousand*

6000 5.98×10^4

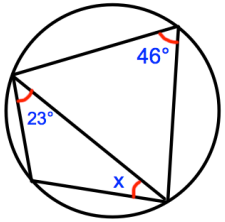

Find x

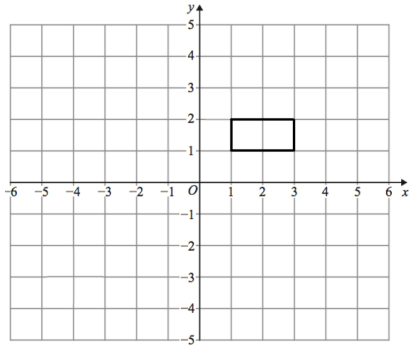

Enlarge the rectangle by scale factor –2, using the origin as centre of enlargement.

The bearing of A from B is 065°

Find the bearing of B from A.

© Corbettmaths 2016

www.corbettmaths.com