Name: _____ 5-a-day Higher

17th April

Corbettmaths

Simplify √20

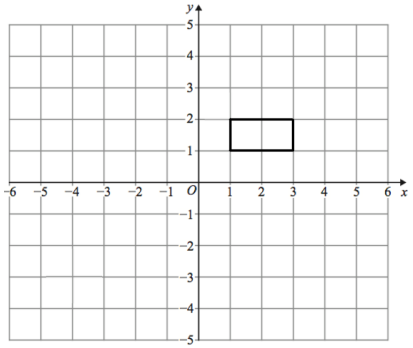

Enlarge the rectangle by scale factor –2, using (1, 0) as centre of enlargement.

A cylinder has radius 5cm and length 10cm.

A sphere has the same volume as the cylinder.

What is the radius of the sphere?

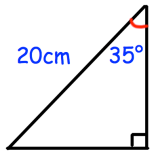

Calculate the perimeter of the triangle.

Name: _____ 5-a-day Higher

17th April

Corbettmaths

Simplify √20

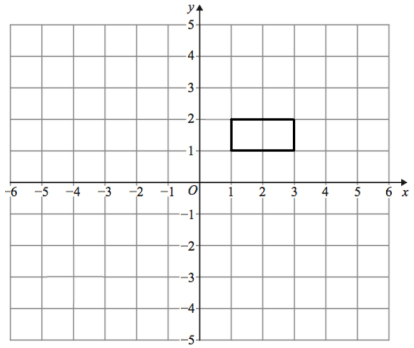

Enlarge the rectangle by scale factor –2, using (1, 0) as centre of enlargement.

A cylinder has radius 5cm and length 10cm.

A sphere has the same volume as the cylinder.

What is the radius of the sphere?

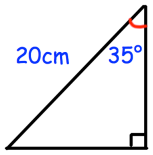

Calculate the perimeter of the triangle.

© Corbettmaths 2016 www.corbettmaths.com