Name: _____ 5-a-day Higher

21st April

Corbettmaths

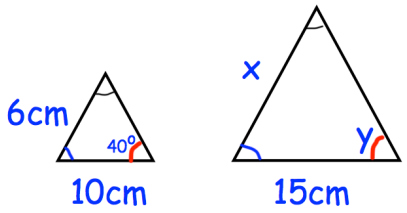

What is the sum of the interior angles of a 20-sided polygon?

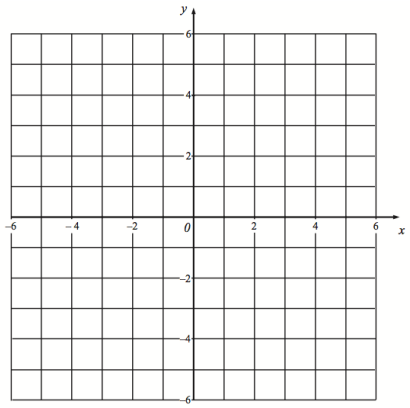

Work out side length, x

Work out angle y

Write down the Sine Rule

Write down the Cosine Rule

On the grid, label the region that satisfies all three of these inequalities

$x < 2$ $y > -1$ $y < x$

Name: _____ 5-a-day Higher

21st April

Corbettmaths

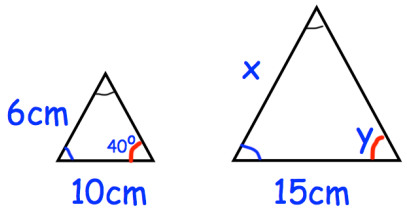

What is the sum of the interior angles of a 20-sided polygon?

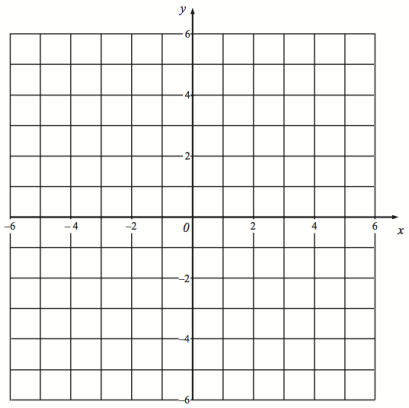

Work out side length, x

Work out angle y

Write down the Sine Rule

Write down the Cosine Rule

On the grid, label the region that satisfies all three of these inequalities

$x < 2$ $y > -1$ $y < x$

© Corbettmaths 2016 www.corbettmaths.com