Name: _____ 5-a-day Higher

8th April

Corbettmaths

Work out 36^0

Work out $49\frac{1}{2}$

A coin is flipped three times.

What is the probability of getting three tails?

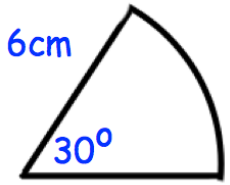

Calculate the perimeter.

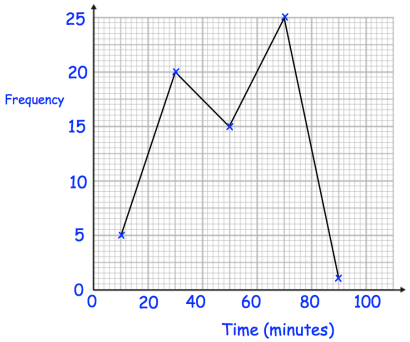

The frequency polygon shows information on how long people spend in a swimming pool.

How many people were surveyed?

Calculate an estimate of the mean time spent in the swimming pool.

© Corbettmaths 2016

Name: _____ 5-a-day Higher

8th April

Corbettmaths

Work out 36^0

Work out $49\frac{1}{2}$

A coin is flipped three times.

What is the probability of getting three tails?

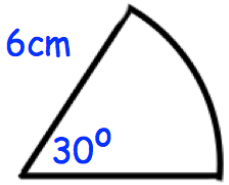

Calculate the perimeter.

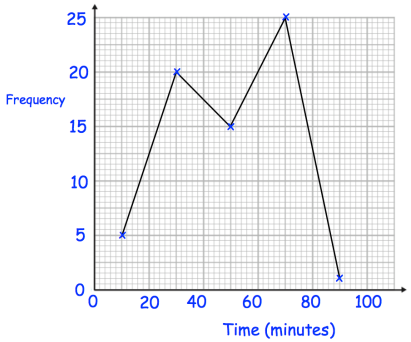

The frequency polygon shows information on how long people spend in a swimming pool.

How many people were surveyed?

Calculate an estimate of the mean time spent in the swimming pool.

© Corbettmaths 2016

www.corbettmaths.com