Name: _____ 5-a-day Numeracy

17th April

Corbettmaths

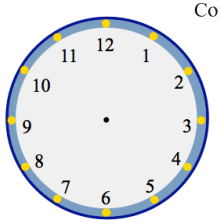

Show the time 11:25 on the clock

Work out 10 + 2 x 4

Work out 10 ÷ 2 + 12 ÷ 3

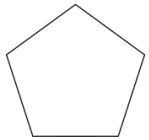

Name _____

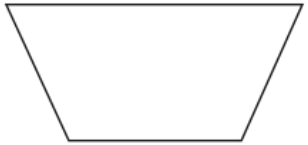

Name _____

meter reading

Jan 5463

June 5651

How many units of electricity have been used?

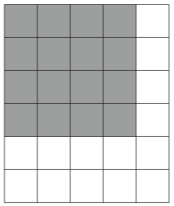

What fraction of the grid is shaded?

Give your answer in its simplest form.

© Corbettmaths 2015

Name: _____ 5-a-day Numeracy

17th April

Corbettmaths

Show the time 11:25 on the clock

Work out 10 + 2 x 4

Work out 10 ÷ 2 + 12 ÷ 3

Name _____

Name _____

meter reading

Jan 5463

June 5651

How many units of electricity have been used?

What fraction of the grid is shaded?

Give your answer in its simplest form.

© Corbettmaths 2015

www.corbettmaths.com