Name: _____ 5-a-day Numeracy

19th April

Corbettmaths

500 - 272	383 + 921
How many seconds are in 6 minutes?	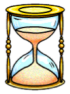
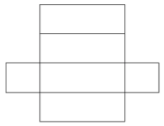 Shown is the net for which 3D shape?	How many vertices does the 3D shape have?
Work out 17 squared	Work out 2^3
At a school concert, each drink costs 80p. James buys some drinks and pays with a £5 note. He gets 20p change.	How many drinks did James buy?

© Corbettmaths 2015

Name: _____ 5-a-day Numeracy

19th April

Corbettmaths

500 - 272	383 + 921
How many seconds are in 6 minutes?	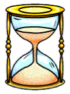
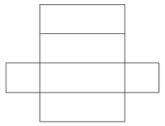 Shown is the net for which 3D shape?	How many vertices does the 3D shape have?
Work out 17 squared	Work out 2^3
At a school concert, each drink costs 80p. James buys some drinks and pays with a £5 note. He gets 20p change.	How many drinks did James buy?

© Corbettmaths 2015 www.corbettmaths.com