Name: _____ 5-a-day Numeracy

24th April

Corbettmaths

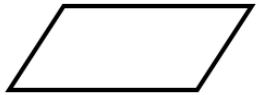	Name this shape
A bus can hold 48 passengers. How many passengers can 9 buses hold?	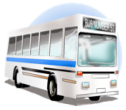
1.2 1.6 2.0 2.4 __ __	7 6.5 6 5.5 __ __
Double 383	Treble 600
Calculate the perimeter of a rectangle that has length 10cm and width 6cm.	

© Corbettmaths 2015

Name: _____ 5-a-day Numeracy

24th April

Corbettmaths

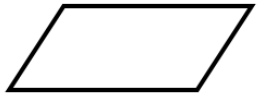	Name this shape
A bus can hold 48 passengers. How many passengers can 9 buses hold?	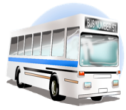
1.2 1.6 2.0 2.4 __ __	7 6.5 6 5.5 __ __
Double 383	Treble 600
Calculate the perimeter of a rectangle that has length 10cm and width 6cm.	

© Corbettmaths 2015

www.corbettmaths.com