Name: _____ 5-a-day Foundation Plus

26th February

Corbettmaths

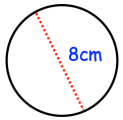

Expand and simplify

$(x + 5)^2$

Calculate the area of the circle.
Leave your answer in terms of π

The cost of an Xbox is £ x
A Playstation costs £15 more than an Xbox.
The total cost of an Xbox and a Playstation is £335.

Find the cost of a Playstation.

A line has gradient 7 and passes through the point (0, 2).

Write down the equation of the line.

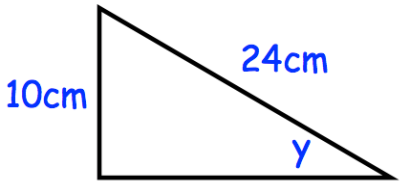

Calculate angle y in this right angled triangle.

© Corbettmaths 2015

Name: _____ 5-a-day Foundation Plus

26th February

Corbettmaths

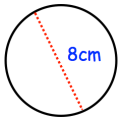

Expand and simplify

$(x + 5)^2$

Calculate the area of the circle.
Leave your answer in terms of π

The cost of an Xbox is £ x
A Playstation costs £15 more than an Xbox.
The total cost of an Xbox and a Playstation is £335.

Find the cost of a Playstation.

A line has gradient 7 and passes through the point (0, 2).

Write down the equation of the line.

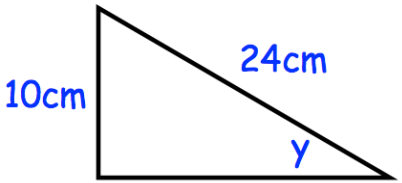

Calculate angle y in this right angled triangle.

© Corbettmaths 2015

www.corbettmaths.com