Name: _____ 5-a-day Foundation Plus

**27th February**

Corbettmaths

Expand and simplify
$(3p + 2)(2p - 1)$

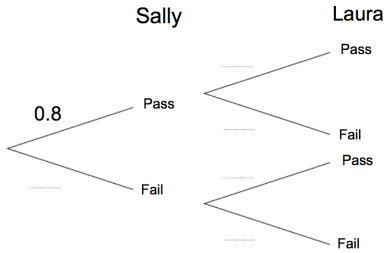

The probability of Sally passing an exam is 0.8
The probability of Laura passing an exam is 0.6

Complete the tree diagram

Find the probability that only one girl passes.

Find the volume of a piece of wood that has a mass of 200g and density of 0.65g/cm³

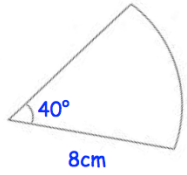

Find the area of the sector.

Name: _____ 5-a-day Foundation Plus

**27th February**

Corbettmaths

Expand and simplify
$(3p + 2)(2p - 1)$

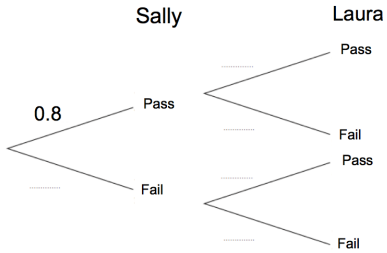

The probability of Sally passing an exam is 0.8
The probability of Laura passing an exam is 0.6

Complete the tree diagram

Find the probability that only one girl passes.

Find the volume of a piece of wood that has a mass of 200g and density of 0.65g/cm³

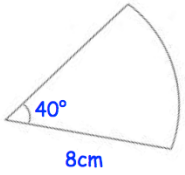

Find the area of the sector.