Name: _____ 5-a-day Foundation Plus

4th February

Corbettmaths

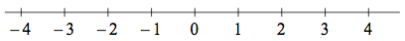

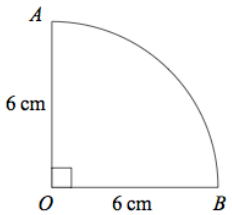

Solve 4x - 1 < 7

Represent the answer on the number line

Calculate the area of this sector.

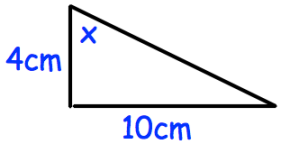

Shown is a right angled triangle

Find x

Solve the simultaneous equations

$2x + y = 21$

$x - 2y = 8$

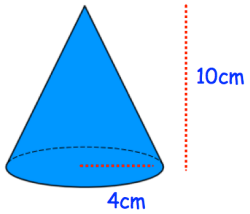

Calculate the volume of the cone.

© Corbettmaths 2015 www.corbettmaths.com

Name: _____ 5-a-day Foundation Plus

4th February

Corbettmaths

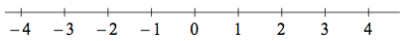

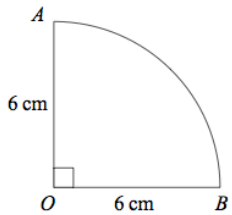

Solve 4x - 1 < 7

Represent the answer on the number line

Calculate the area of this sector.

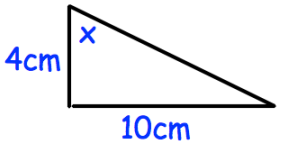

Shown is a right angled triangle

Find x

Solve the simultaneous equations

$2x + y = 21$

$x - 2y = 8$

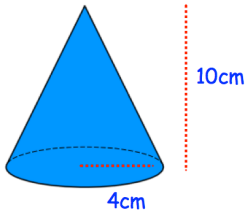

Calculate the volume of the cone.

© Corbettmaths 2015 www.corbettmaths.com