Name: _____ 5-a-day Higher

15th February

Corbettmaths

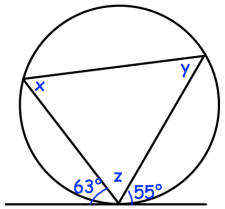

Find x, y and z.

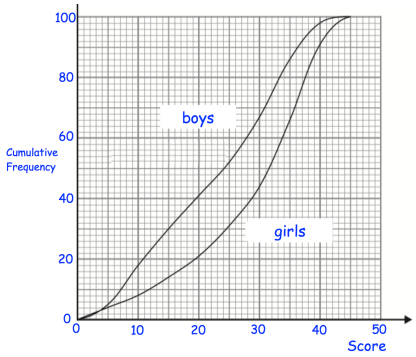

Make y the subject of:

ay + c = 5c - my

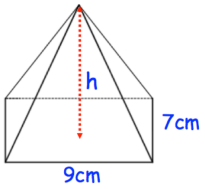

Estimate how many boys scored over 20 marks?

Estimate how many girls scored over 20 marks?

Shown is a pyramid with volume 126cm³
Work out the vertical height.

© Corbettmaths 2016

Name: _____ 5-a-day Higher

15th February

Corbettmaths

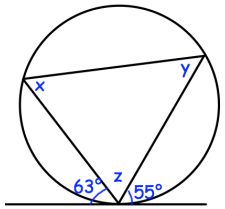

Find x, y and z.

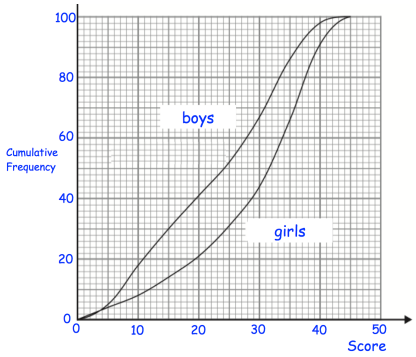

Make y the subject of:

ay + c = 5c - my

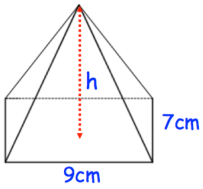

Estimate how many boys scored over 20 marks?

Estimate how many girls scored over 20 marks?

Shown is a pyramid with volume 126cm³
Work out the vertical height.

© Corbettmaths 2016