Name: _____ 5-a-day Higher

20th February

Corbettmaths

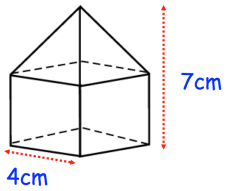

Calculate the distance between (-2, 1) and (4, -5).

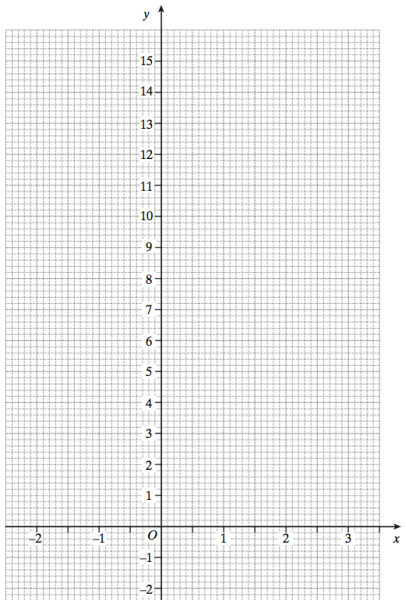

Shown is a shape made from a cube and a pyramid.
Calculate the volume

Draw the graph $y = 4x + 3$

Draw the graph $y = x^2 + x - 1$

Write down the coordinates of where the two graphs intersect.

© Corbettmaths 2016

Name: _____ 5-a-day Higher

20th February

Corbettmaths

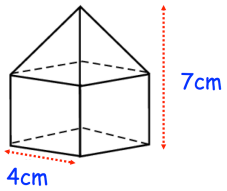

Calculate the distance between (-2, 1) and (4, -5).

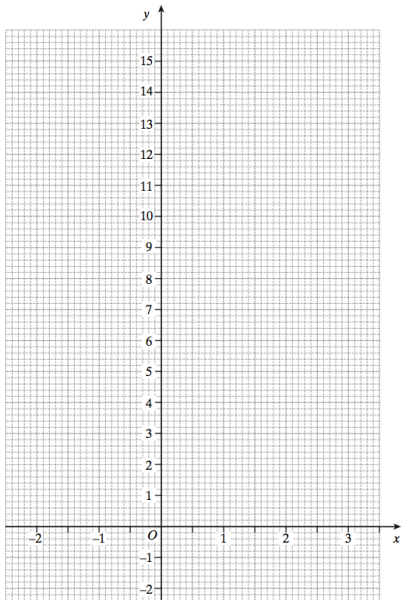

Shown is a shape made from a cube and a pyramid.
Calculate the volume

Draw the graph $y = 4x + 3$

Draw the graph $y = x^2 + x - 1$

Write down the coordinates of where the two graphs intersect.

© Corbettmaths 2016

www.corbettmaths.com