Name: _____ 5-a-day Higher

23rd February

Corbettmaths

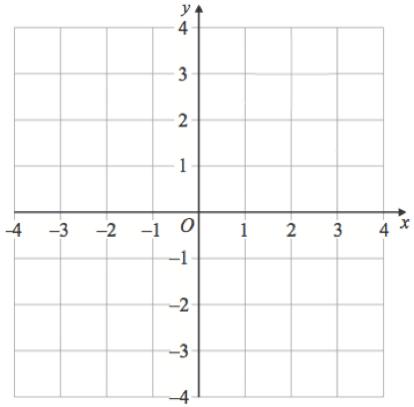

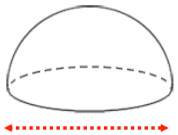

Show the region which satisfies

$y > x - 1$
$y \leq 3$
$y > 2 - x$

Calculate the volume of the hemisphere.

Solve $y^2 - 6y = 27$

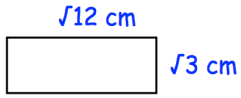

Find the area of the rectangle

Name: _____ 5-a-day Higher

23rd February

Corbettmaths

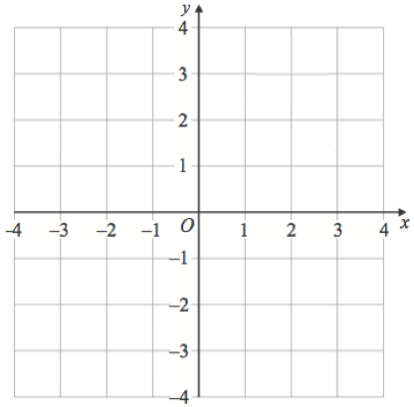

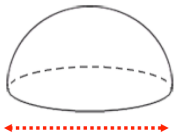

Show the region which satisfies

$y > x - 1$
$y \leq 3$
$y > 2 - x$

Calculate the volume of the hemisphere.

Solve $y^2 - 6y = 27$

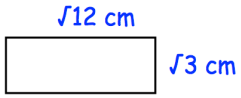

Find the area of the rectangle

© Corbettmaths 2016 www.corbettmaths.com