Name: _____ 5-a-day Higher

25th February

Corbettmaths

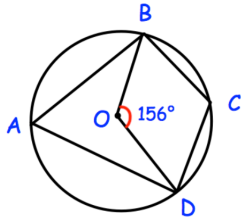

Simplify

$(5xy^2)^3$

Find the size of BCD.

Simplify $\sqrt{27}$

Simplify $\sqrt{300}$

The lightest female rugby player is 51kg.
The lower quartile is 60kg.
The median is 71kg.
The range is 32kg and interquartile range is 14kg.

Draw a box plot to show this information

Factorise $3y^2 + 10y - 8$

© Corbettmaths 2016

Name: _____ 5-a-day Higher

25th February

Corbettmaths

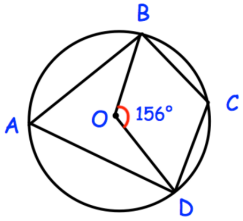

Simplify

$(5xy^2)^3$

Find the size of BCD.

Simplify $\sqrt{27}$

Simplify $\sqrt{300}$

The lightest female rugby player is 51kg.
The lower quartile is 60kg.
The median is 71kg.
The range is 32kg and interquartile range is 14kg.

Draw a box plot to show this information

Factorise $3y^2 + 10y - 8$

© Corbettmaths 2016

www.corbettmaths.com