Name: _____ 5-a-day Higher

3rd February

Corbettmaths

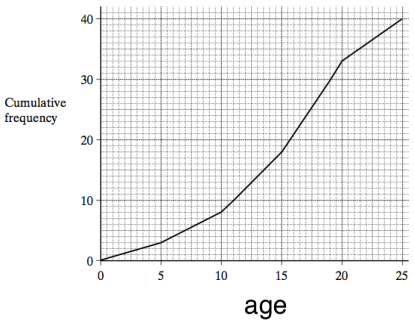

What is the median age?

What is the interquartile range?

Write 0.899999999… as a fraction

Factorise $2y^2 + 7y - 15$

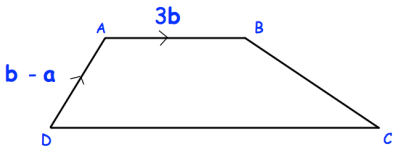

AB and DC are parallel.
DC = 2AB

Write down a vector for $\overrightarrow{BC}$

Name: _____ 5-a-day Higher

3rd February

Corbettmaths

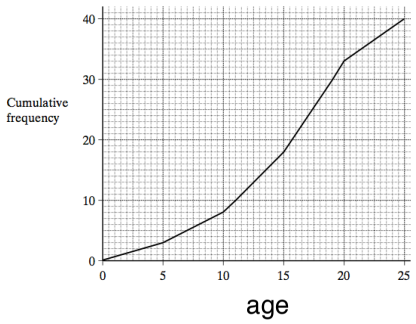

What is the median age?

What is the interquartile range?

Write 0.899999999… as a fraction

Factorise $2y^2 + 7y - 15$

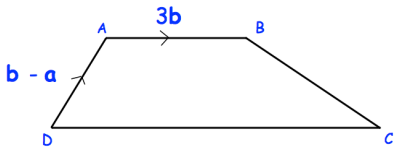

AB and DC are parallel.
DC = 2AB

Write down a vector for $\overrightarrow{BC}$

© Corbettmaths 2016 www.corbettmaths.com