Name: _____ 5-a-day Higher

4th February

Corbettmaths

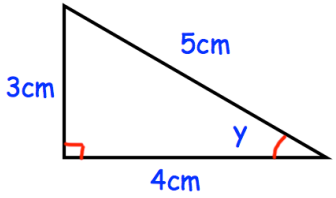

Write down the value of Sin y.

Write down the value of Cos y.

Write down the value of Tan y.

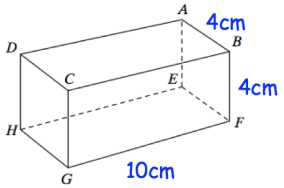

Work out the length of EG

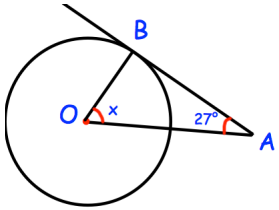

AB is a tangent.
Find x.

The heights of 6 plants are listed below. Each height is given to one decimal place.

4.5cm	7.2cm	8.1cm
9.6cm	9.1cm	3.1cm

Work out the smallest possible mean.

© Corbettmaths 2016

Name: _____ 5-a-day Higher

4th February

Corbettmaths

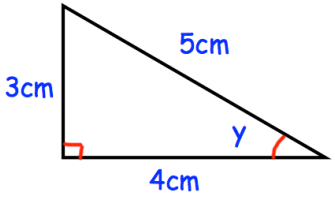

Write down the value of Sin y.

Write down the value of Cos y.

Write down the value of Tan y.

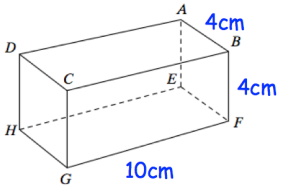

Work out the length of EG

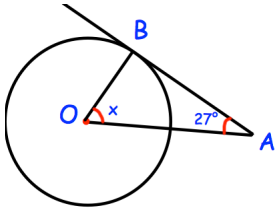

AB is a tangent.
Find x.

The heights of 6 plants are listed below. Each height is given to one decimal place.

4.5cm	7.2cm	8.1cm
9.6cm	9.1cm	3.1cm

Work out the smallest possible mean.

© Corbettmaths 2016

www.corbettmaths.com