Name: _____ 5-a-day Higher

6th February

Corbettmaths

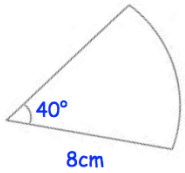

Find the area of the sector.

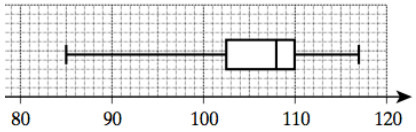

Write down the Sine Rule

Write down the Cosine Rule

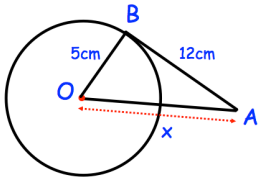

The IQs of some children are shown above.

Two are chosen at random.

What is the probability of both have an IQ over 110?

AB is a tangent.
Find x

Solve $2x^2 - 11x + 15 = 0$ using factorisation.

© Corbettmaths 2016

Name: _____ 5-a-day Higher

6th February

Corbettmaths

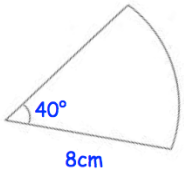

Find the area of the sector.

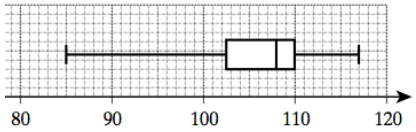

Write down the Sine Rule

Write down the Cosine Rule

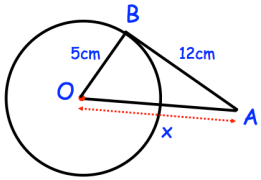

The IQs of some children are shown above.

Two are chosen at random.

What is the probability of both have an IQ over 110?

AB is a tangent.
Find x

Solve $2x^2 - 11x + 15 = 0$ using factorisation.

© Corbettmaths 2016

www.corbettmaths.com