Name: _____ 5-a-day Higher Plus

14th February

Corbettmaths

$$\frac{4x^2 - 25}{6x^2 - 11x - 10}$$

Simplify fully

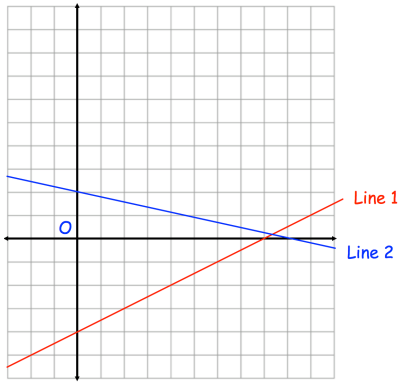

Find the value of x

$$2^x \times 4^{x+3} = 16$$

Line 1 has equation $y = {}^3/_2 x - 24$

Find the equation of Line 2

Are the lines perpendicular?

A triangle has sides of 8cm, 9cm and 13cm.

Calculate the difference between the smallest and largest angles.

Name: _____ 5-a-day Higher Plus

14th February

Corbettmaths

$$\frac{4x^2 - 25}{6x^2 - 11x - 10}$$

Simplify fully

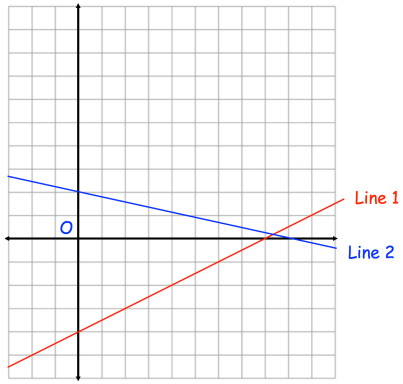

Find the value of x

$$2^x \times 4^{x+3} = 16$$

Line 1 has equation $y = {}^3/_2 x - 24$

Find the equation of Line 2

Are the lines perpendicular?

A triangle has sides of 8cm, 9cm and 13cm.

Calculate the difference between the smallest and largest angles.

© Corbettmaths 2017 www.corbettmaths.com