Name: _____ 5-a-day Higher Plus

22nd February

Corbettmaths

Write 0.0282828… as a simplified fraction

$$\frac{10 - \sqrt{32}}{\sqrt{2}} = a + b\sqrt{2}$$

where a and b are integers.

Find the values of a and b.

Solve the inequality
$x^2 + 2x - 35 > 0$

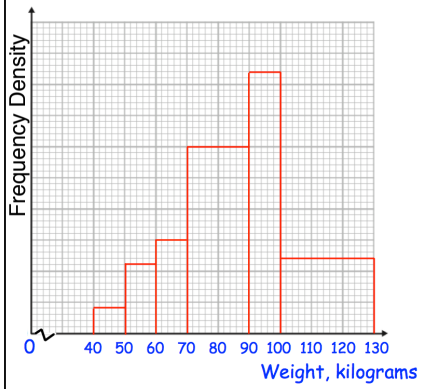

Shown are the weights of some atheletes

Work out an estimate of the median

Work out an estimate of the lower quartile

Name: _____ 5-a-day Higher Plus

22nd February

Corbettmaths

Write 0.0282828… as a simplified fraction

$$\frac{10 - \sqrt{32}}{\sqrt{2}} = a + b\sqrt{2}$$

where a and b are integers.

Find the values of a and b.

Solve the inequality
$x^2 + 2x - 35 > 0$

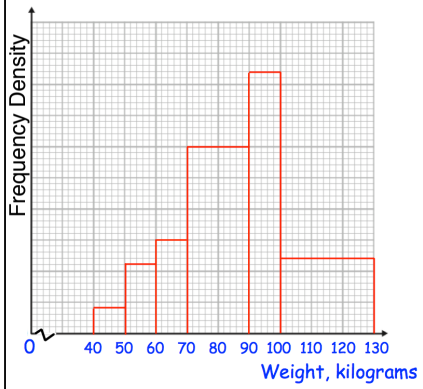

Shown are the weights of some atheletes

Work out an estimate of the median

Work out an estimate of the lower quartile

© Corbettmaths 2017 www.corbettmaths.com