Name: _____ 5-a-day Numeracy

25th February

Corbettmaths

A telephone call is 20p for 5 minutes.

How much will 20 minutes cost?

Bill is 1.35m tall.

Vicky is 0.4m shorter than Bill.

What is Vicky's height?

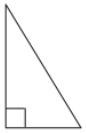

What is the name of this type of triangle?

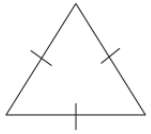

What is the name of this type of triangle?

Work out

3276 ÷ 7

☐ ÷ 10 = 0.05

© Corbettmaths 2015

Name: _____ 5-a-day Numeracy

25th February

Corbettmaths

A telephone call is 20p for 5 minutes.

How much will 20 minutes cost?

Bill is 1.35m tall.

Vicky is 0.4m shorter than Bill.

What is Vicky's height?

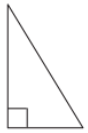

What is the name of this type of triangle?

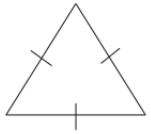

What is the name of this type of triangle?

Work out

3276 ÷ 7

☐ ÷ 10 = 0.05

© Corbettmaths 2015

www.corbettmaths.com