Name: _____ 5-a-day Numeracy

28th February

Corbettmaths

10^2

$5^2 + 4^2$

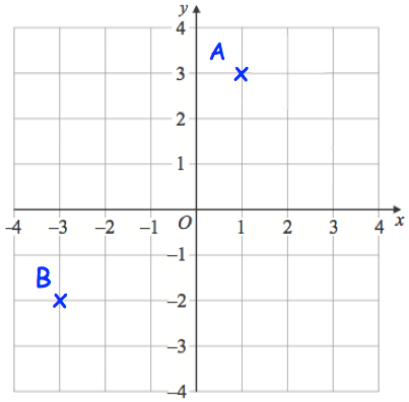

Write down the coordinates of the point A.

Write down the coordinates of the point B.

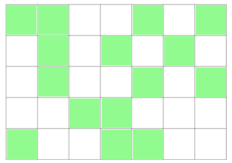

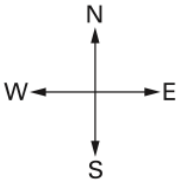

What fraction of the grid is shaded?

Bob is facing South. He turns clockwise through 90 degrees.

Which direction is he now facing?

© Corbettmaths 2015

Name: _____ 5-a-day Numeracy

28th February

Corbettmaths

10^2

$5^2 + 4^2$

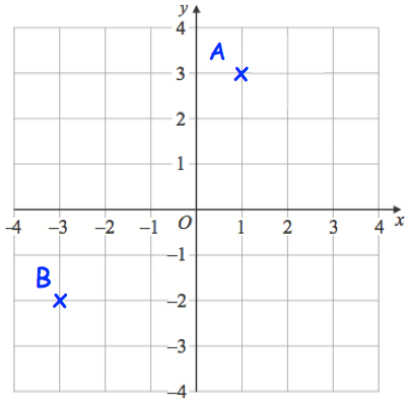

Write down the coordinates of the point A.

Write down the coordinates of the point B.

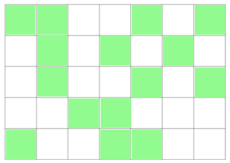

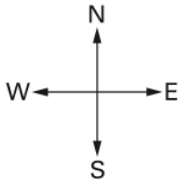

What fraction of the grid is shaded?

Bob is facing South. He turns clockwise through 90 degrees.

Which direction is he now facing?

© Corbettmaths 2015

www.corbettmaths.com