Name: _____ 5-a-day Foundation

19th January

Corbettmaths

6 x -4

-7 x -4

From the list of numbers

3 6 8 14 16
28 41 64

write down the cube numbers

write down the cube root of 27.

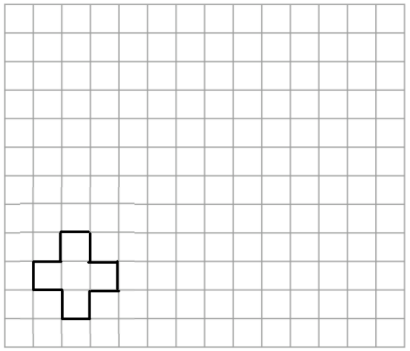

Enlarge the shape by scale factor 3

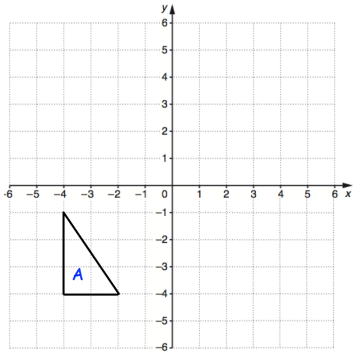

Reflect triangle A in the x-axis.

Make *w* the subject of the formula

$$y = 3w - a$$

Name: _____ 5-a-day Foundation

19th January

Corbettmaths

6 x -4

-7 x -4

From the list of numbers

3 6 8 14 16
28 41 64

write down the cube numbers

write down the cube root of 27.

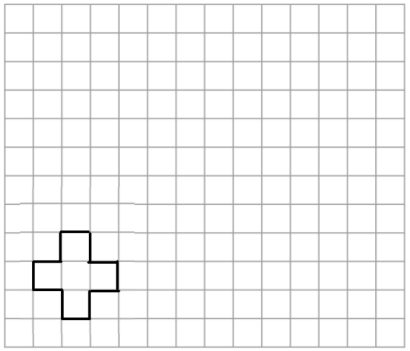

Enlarge the shape by scale factor 3

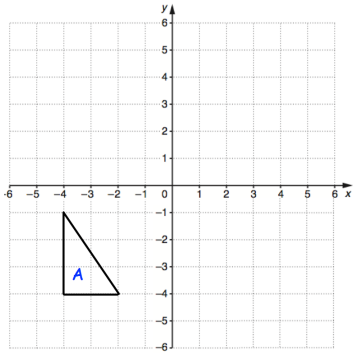

Reflect triangle A in the x-axis.

Make *w* the subject of the formula

$$y = 3w - a$$

© Corbettmaths 2015 www.corbettmaths.com