Name: _____ 5-a-day Foundation

8th January

Corbettmaths

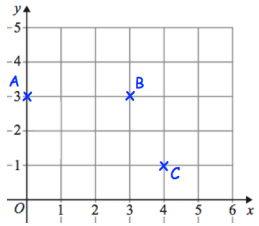

Write 0.4 as a fraction

ABCD is a parallelogram.
Complete the parallelogram and write down the coordinates of D.

(..... , ...)

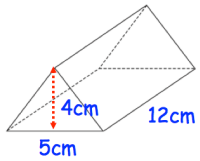

Increase 40 miles by 43%

Find the volume of the prism.

The probability of winning a game is 0.3.

Jayne plays the game 200 times.

How many times should she lose the game?

© Corbettmaths 2015

Name: _____ 5-a-day Foundation

8th January

Corbettmaths

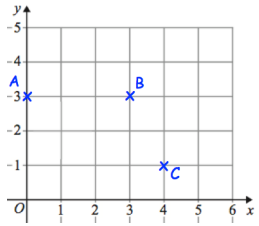

Write 0.4 as a fraction

ABCD is a parallelogram.
Complete the parallelogram and write down the coordinates of D.

(..... , ...)

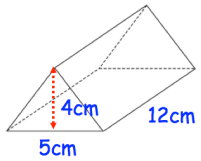

Increase 40 miles by 43%

Find the volume of the prism.

The probability of winning a game is 0.3.

Jayne plays the game 200 times.

How many times should she lose the game?

© Corbettmaths 2015

www.corbettmaths.com