Name: _____ 5-a-day Foundation Plus

11th January

Corbettmaths

David is x years old
Martin is 3 years older than David
The sum of their ages is 37

Write an equation based on this information

Solve the equation

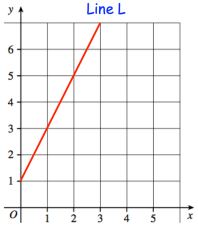

Work out the gradient of line L

Not drawn to scale

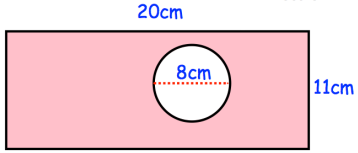

Calculate the shaded area

Solve the simultaneous equations

$$5x - 2y = 4$$
$$3x - 6y = 6$$

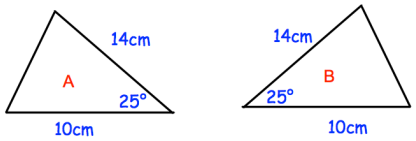

State the condition why these triangles are congruent.

Name: _____ 5-a-day Foundation Plus

11th January

Corbettmaths

David is x years old
Martin is 3 years older than David
The sum of their ages is 37

Write an equation based on this information

Solve the equation

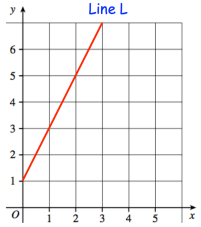

Work out the gradient of line L

Not drawn to scale

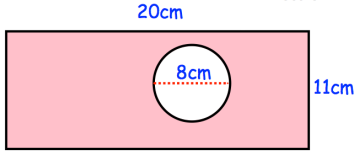

Calculate the shaded area

Solve the simultaneous equations

$$5x - 2y = 4$$
$$3x - 6y = 6$$

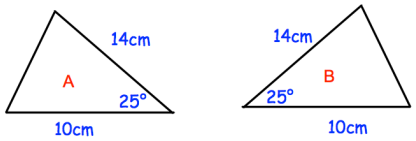

State the condition why these triangles are congruent.

© Corbettmaths 2015 www.corbettmaths.com