Name: _____ 5-a-day Foundation Plus

7th January

Corbettmaths

What is the reciprocal of 4?

What is the reciprocal of 0.5?

$1\frac{1}{2} \times 3\frac{1}{3}$

Martin runs 2 kilometres in 2 minutes.

Calculate his average speed.
Give your answer in m/s

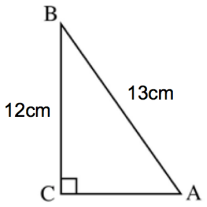

Calculate the size of angle BAC.

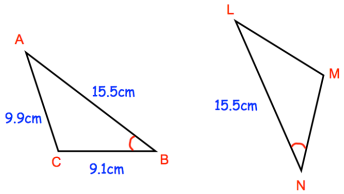

ABC and LMN are congruent triangles.
Angle B = Angle N

Write down the length of LM.

© Corbettmaths 2015

Name: _____ 5-a-day Foundation Plus

7th January

Corbettmaths

What is the reciprocal of 4?

What is the reciprocal of 0.5?

$1\frac{1}{2} \times 3\frac{1}{3}$

Martin runs 2 kilometres in 2 minutes.

Calculate his average speed.
Give your answer in m/s

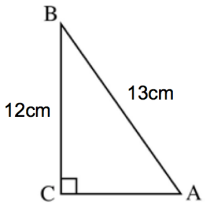

Calculate the size of angle BAC.

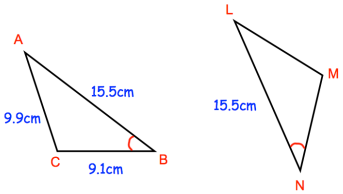

ABC and LMN are congruent triangles.
Angle B = Angle N

Write down the length of LM.

© Corbettmaths 2015 www.corbettmaths.com