Name: _____ 5-a-day Higher

1st January

Corbettmaths

A is directly proportional to the square root of B.

When A = 50, B = 4.

Find A in terms of B.

Solve $x^2 = 51 + 14x$

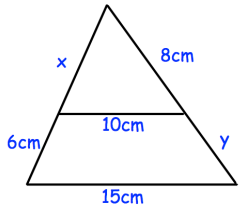

Find x and y.

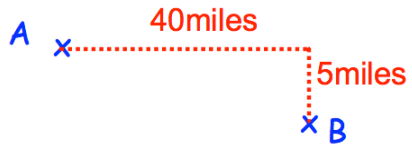

Calculate bearing of A from B.

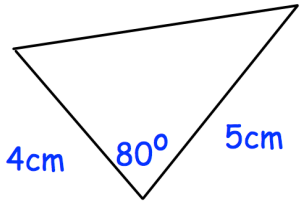

Work out the length of the missing side.

© Corbettmaths 2016

Name: _____ 5-a-day Higher

1st January

Corbettmaths

A is directly proportional to the square root of B.

When A = 50, B = 4.

Find A in terms of B.

Solve $x^2 = 51 + 14x$

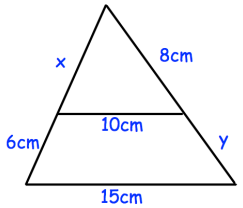

Find x and y.

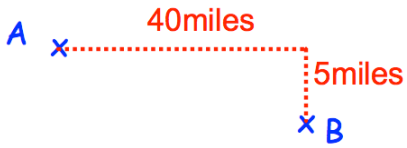

Calculate bearing of A from B.

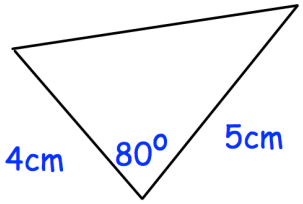

Work out the length of the missing side.

© Corbettmaths 2016

www.corbettmaths.com