Name: _____ 5-a-day Higher

17th January

Corbettmaths

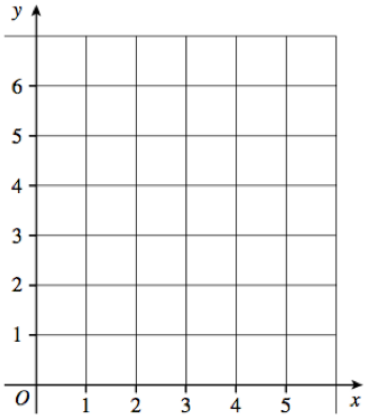

On the grid, clearly indicate the region that satisfies all these inequalities.

$x \geq 3$ $y \geq 1$ $x + y \leq 5$

Make x the subject of

$\frac{1}{3}w = \frac{1}{4}x + t$

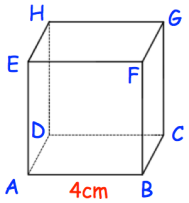

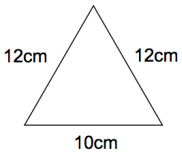

Shown is a cube with side length 4cm.
Calculate the length AG

Shown is an isosceles triangle.
Calculate its area.

© Corbettmaths 2016

Name: _____ 5-a-day Higher

17th January

Corbettmaths

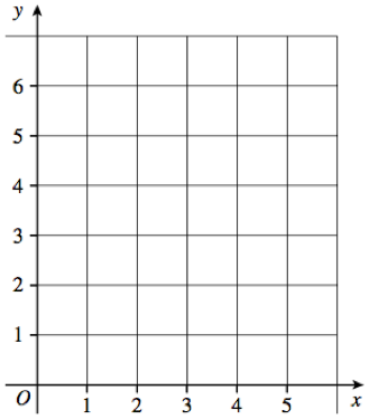

On the grid, clearly indicate the region that satisfies all these inequalities.

$x \geq 3$ $y \geq 1$ $x + y \leq 5$

Make x the subject of

$\frac{1}{3}w = \frac{1}{4}x + t$

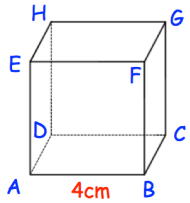

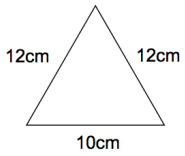

Shown is a cube with side length 4cm.
Calculate the length AG

Shown is an isosceles triangle.
Calculate its area.

© Corbettmaths 2016