Name: _____ 5-a-day Numeracy

10th January

Corbettmaths

The circumference of the Earth is **forty thousand and seventy five** kilometres.

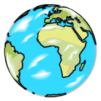

Write **forty thousand and seventy five** in figures.

Work out

$\frac{3}{4}$ of 36

141 ÷ 3

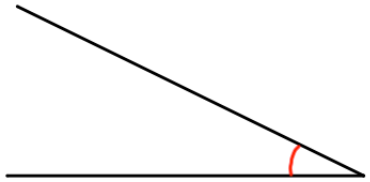

Measure the angle shown

The temperature outside was 4°C this morning.

It has fallen by 6°C.

What is the temperature?

© Corbettmaths 2015

Name: _____ 5-a-day Numeracy

10th January

Corbettmaths

The circumference of the Earth is **forty thousand and seventy five** kilometres.

Write **forty thousand and seventy five** in figures.

Work out

$\frac{3}{4}$ of 36

141 ÷ 3

Measure the angle shown

The temperature outside was 4°C this morning.

It has fallen by 6°C.

What is the temperature?

© Corbettmaths 2015

www.corbettmaths.com