Name: _____ 5-a-day Numeracy

16th January

Corbettmaths

Work out 837 add 292

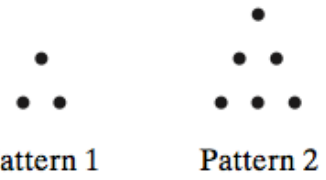

Draw pattern 3

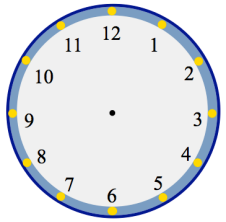

Show the time 4:15 on the clock

Work out

$\frac{3}{8}$ of 16

Simplify

$\frac{15}{25}$

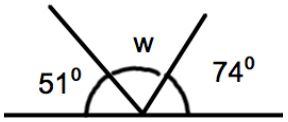

Find the size of the angle w.

Name: _____ 5-a-day Numeracy

16th January

Corbettmaths

Work out 837 add 292

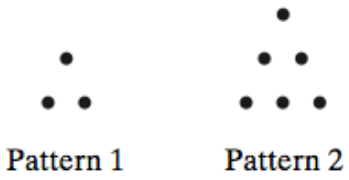

Draw pattern 3

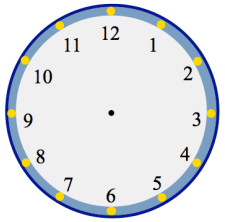

Show the time 4:15 on the clock

Work out

$\frac{3}{8}$ of 16

Simplify

$\frac{15}{25}$

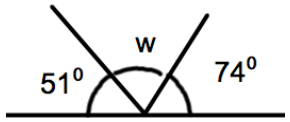

Find the size of the angle w.

© Corbettmaths 2015 www.corbettmaths.com