Name: _____ 5-a-day Numeracy

7th January

Corbettmaths

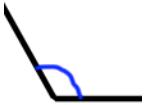

Type of angle: _____

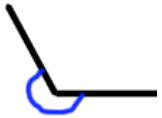

Type of angle: _____

Work out 1.8 add 4.3

Work out

6 x 4 + 1

Work out

40 - 10 x 2

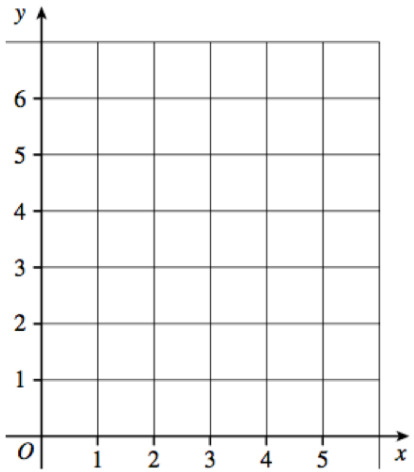

Plot the point (0, 3). Label the point A.

Plot the point (4, 2). Label the point B.

© Corbettmaths 2015

Name: _____ 5-a-day Numeracy

7th January

Corbettmaths

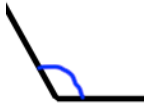

Type of angle: _____

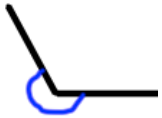

Type of angle: _____

Work out 1.8 add 4.3

Work out

6 x 4 + 1

Work out

40 - 10 x 2

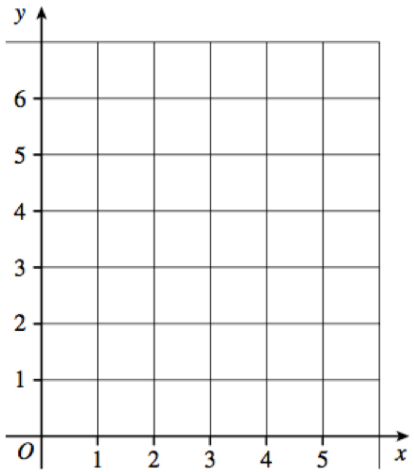

Plot the point (0, 3). Label the point A.

Plot the point (4, 2). Label the point B.

© Corbettmaths 2015 www.corbettmaths.com