Name: _____ 5-a-day Foundation Plus

12th June

Corbettmaths

Work out

$$10^{-2}$$

Give your answer as a fraction.

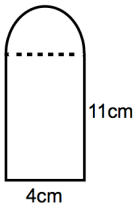

Shown is a compound shape made from a rectangle and semi-circle.
Calculate the perimeter of the shape.

Expand and simplify

5(3x + 2) - 3(2x - 5)

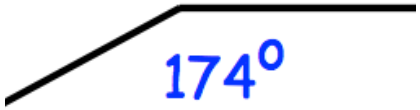

Shown is part of a regular polygon.
How many sides does it have?

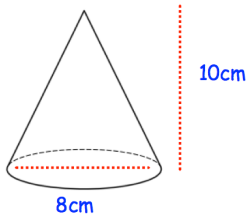

Calculate the volume of the cone.

© Corbettmaths 2015

Name: _____ 5-a-day Foundation Plus

12th June

Corbettmaths

Work out

$$10^{-2}$$

Give your answer as a fraction.

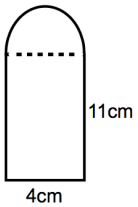

Shown is a compound shape made from a rectangle and semi-circle.
Calculate the perimeter of the shape.

Expand and simplify

5(3x + 2) - 3(2x - 5)

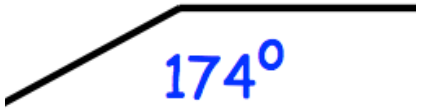

Shown is part of a regular polygon.
How many sides does it have?

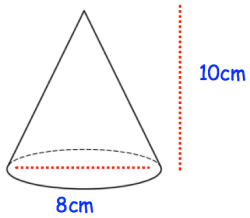

Calculate the volume of the cone.

© Corbettmaths 2015 www.corbettmaths.com