Name: _____ 5-a-day Foundation Plus

28th June

Corbettmaths

A bag contains white and red beads in the ratio 5:9

What fraction of the counters are red?

Frances organised a charity concert.
Each ticket costs £20.
There 400 people to the nearest 10 at the concert.
Work out the maximum possible amount of money raised for charity.

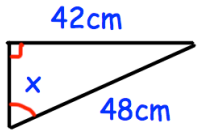

Find x

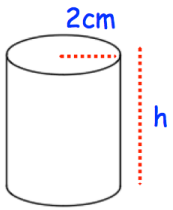

A cylinder has radius 2cm.

The volume of the cylinder is 100cm³
Calculate the height of the cylinder.

Name: _____ 5-a-day Foundation Plus

28th June

Corbettmaths

A bag contains white and red beads in the ratio 5:9

What fraction of the counters are red?

Frances organised a charity concert.
Each ticket costs £20.
There 400 people to the nearest 10 at the concert.
Work out the maximum possible amount of money raised for charity.

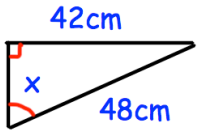

Find x

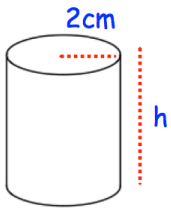

A cylinder has radius 2cm.

The volume of the cylinder is 100cm³
Calculate the height of the cylinder.

© Corbettmaths 2015 www.corbettmaths.com