Name: _____ 5-a-day Foundation Plus

30th June

Corbettmaths

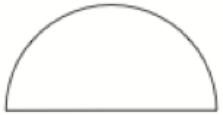

12cm

Calculate the area of this semi-circle.

Leave your answer in terms of π

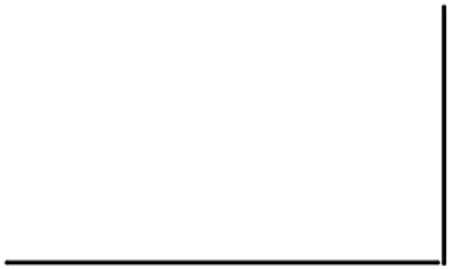

Draw the locus of all points 1cm from the shape below.

Solve

$$\frac{7c + 4}{8} = 11$$

Evaluate

$$4^{-2}$$

© Corbettmaths 2015

Name: _____ 5-a-day Foundation Plus

30th June

Corbettmaths

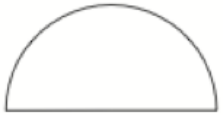

12cm

Calculate the area of this semi-circle.

Leave your answer in terms of π

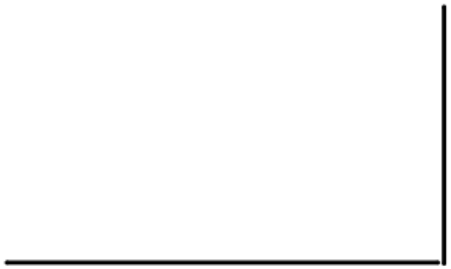

Draw the locus of all points 1cm from the shape below.

Solve

$$\frac{7c + 4}{8} = 11$$

Evaluate

$$4^{-2}$$

© Corbettmaths 2015

www.corbettmaths.com