Name: _____ 5-a-day Foundation Plus

8th June

Corbettmaths

Find the equation of the line passing through

(0, 5) and (2, 11)

Hannah is baking two cakes.

One cake needs 1⅓ cups of milk.
Hannah has 1¼ cups of milk.

How much more milk does Hannah need?

Solve these simultaneous equations

$3x - 3y = 9$
$2x + y = 12$

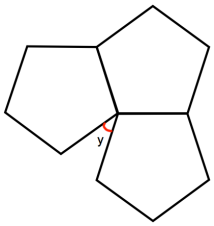

Three identical regular pentagons are joined as shown above.
Work out the size of angle y.

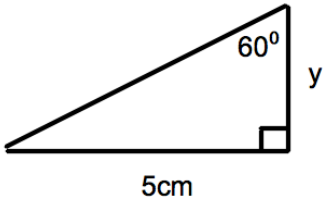

Calculate length y

Name: _____ 5-a-day Foundation Plus

8th June

Corbettmaths

Find the equation of the line passing through

(0, 5) and (2, 11)

Hannah is baking two cakes.

One cake needs 1⅓ cups of milk.
Hannah has 1¼ cups of milk.

How much more milk does Hannah need?

Solve these simultaneous equations

$3x - 3y = 9$
$2x + y = 12$

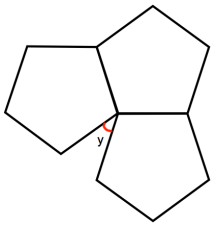

Three identical regular pentagons are joined as shown above.
Work out the size of angle y.

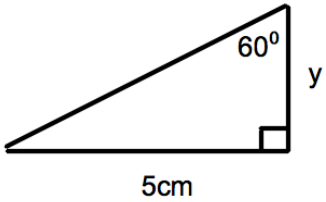

Calculate length y