Name: _____ 5-a-day Foundation

10th June

Corbettmaths

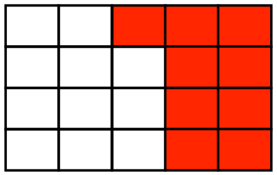

What percentage of the shape is shaded?

7 4 3 8 12 8 7 1 5 7 7

Find the mode

Find the range

Find the median

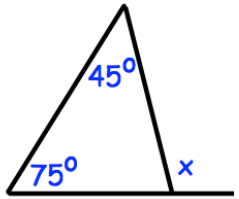

Find x

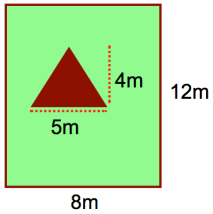

The garden has a triangular vegetable patch and the rest of the garden is grass.
Calculate the area of the garden that is grass.

Factorise

$15y + 20$

© Corbettmaths 2015

Name: _____ 5-a-day Foundation

10th June

Corbettmaths

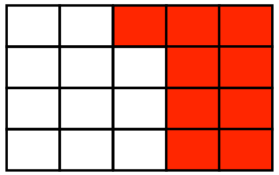

What percentage of the shape is shaded?

7 4 3 8 12 8 7 1 5 7 7

Find the mode

Find the range

Find the median

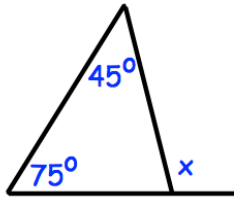

Find x

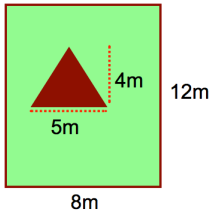

The garden has a triangular vegetable patch and the rest of the garden is grass.
Calculate the area of the garden that is grass.

Factorise

$15y + 20$

© Corbettmaths 2015

www.corbettmaths.com