Name: _____ 5-a-day Foundation

16th June

Corbettmaths

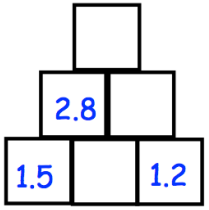

The number in each block is found by adding the two blocks directly beneath it.

Find the missing numbers.

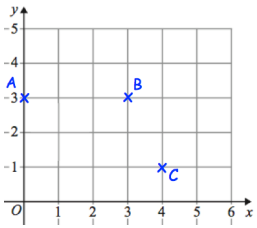

Find the mean of

4 2 5 8 6 4 2 3 5 1

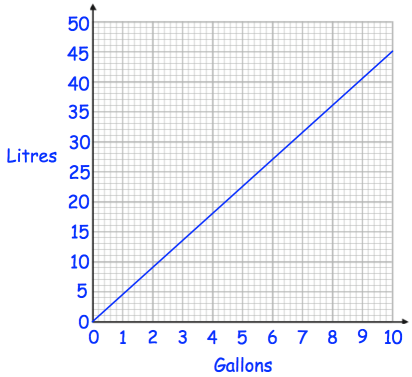

ABCD is a parallelogram.
Write down the coordinates of D

Use the graph to convert 6 gallons to litres.

Use the graph to convert 10 litres to gallons.

© Corbettmaths 2015

Name: _____ 5-a-day Foundation

16th June

Corbettmaths

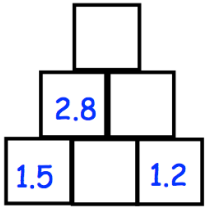

The number in each block is found by adding the two blocks directly beneath it.

Find the missing numbers.

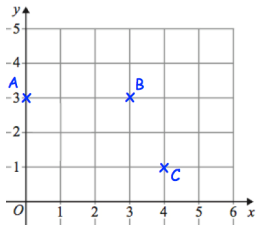

Find the mean of

4 2 5 8 6 4 2 3 5 1

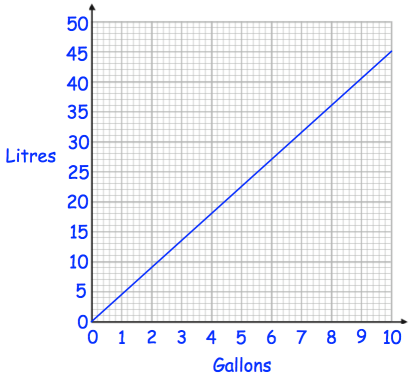

ABCD is a parallelogram.
Write down the coordinates of D

Use the graph to convert 6 gallons to litres.

Use the graph to convert 10 litres to gallons.

© Corbettmaths 2015 www.corbettmaths.com