Name: _____ 5-a-day Foundation

2nd June

Corbettmaths

Work out 10 cubed	Work out the cube root of 64
Write down £1.50 as a fraction of £5	Write that answer as a percentage
Solve 5y – 2 = 28	Solve 6(y + 2) = 54

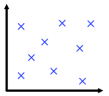

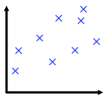

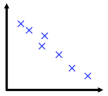

Match each scatter graph to the best description of the type and strength of correlation.

Strong positive correlation

Weak positive correlation

No correlation

Weak negative correlation

Strong negative correlation

© Corbettmaths 2015

Name: _____ 5-a-day Foundation

2nd June

Corbettmaths

Work out 10 cubed	Work out the cube root of 64
Write down £1.50 as a fraction of £5	Write that answer as a percentage
Solve 5y – 2 = 28	Solve 6(y + 2) = 54

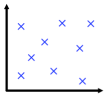

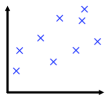

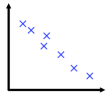

Match each scatter graph to the best description of the type and strength of correlation.

Strong positive correlation

Weak positive correlation

No correlation

Weak negative correlation

Strong negative correlation

© Corbettmaths 2015

www.corbettmaths.com