Name: _____ 5-a-day Foundation

**23rd June**

Corbettmaths

Solve

$w - 2 = 5$

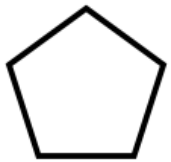

Solve

$\frac{w}{5} = 2$

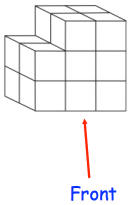

Shown is a regular pentagon.

What is the size of each interior angle?

Draw the front elevation.

Draw the side elevation.

Draw the plan view.

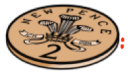

Shown below is a 2 pence coin.

: 0.185cm

Each 2 pence coin is 0.185cm thick.
Stephen builds a tower of 450 2p coins.

How tall is the tower?

© Corbettmaths 2015



Name: _____ 5-a-day Foundation

**23rd June**

Corbettmaths

Solve

$w - 2 = 5$

Solve

$\frac{w}{5} = 2$

Shown is a regular pentagon.

What is the size of each interior angle?

Front

Draw the front elevation.

Draw the side elevation.

Draw the plan view.

Shown below is a 2 pence coin.

: 0.185cm

Each 2 pence coin is 0.185cm thick.
Stephen builds a tower of 450 2p coins.

How tall is the tower?

© Corbettmaths 2015

www.corbettmaths.com